United States by Regions

New England States

- Connecticut
- Maine
- Massachusetts
- New Hampshire
- Rhode Island
- Vermont

Middle Atlantic States

- Delaware
- Maryland
- New Jersey
- New York
- Pennsylvania
- West Virginia

Great Lakes States

- Illinois
- Indiana
- Michigan
- Ohio
- Wisconsin

Southern States

- Alabama
- Arkansas
- Florida
- Georgia
- Kentucky
- Louisiana
- Mississippi
- North Carolina
- South Carolina
- Tennessee
- Virginia

Plains States

- Iowa
- Kansas
- Minnesota
- Missouri
- Nebraska
- North Dakota
- South Dakota

Rocky Mountain States

- Colorado
- Idaho
- Montana
- Nevada
- Utah
- Wyoming

Southwestern States

- Arizona
- New Mexico
- Oklahoma
- Texas

Pacific States

- Alaska
- California
- Hawaii
- Oregon
- Washington

The United States

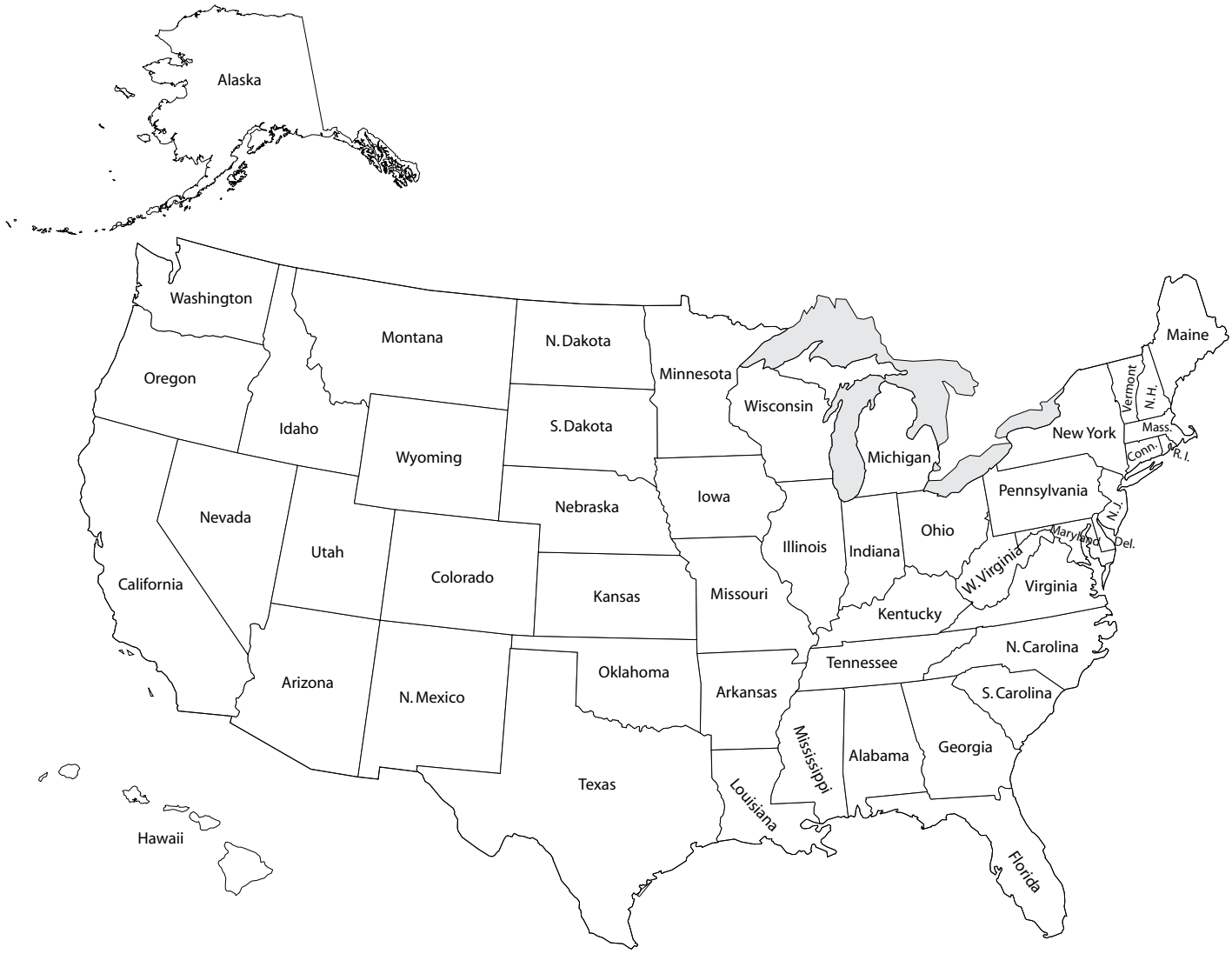

Exercise: Color each of the eight regions a different color.

New England

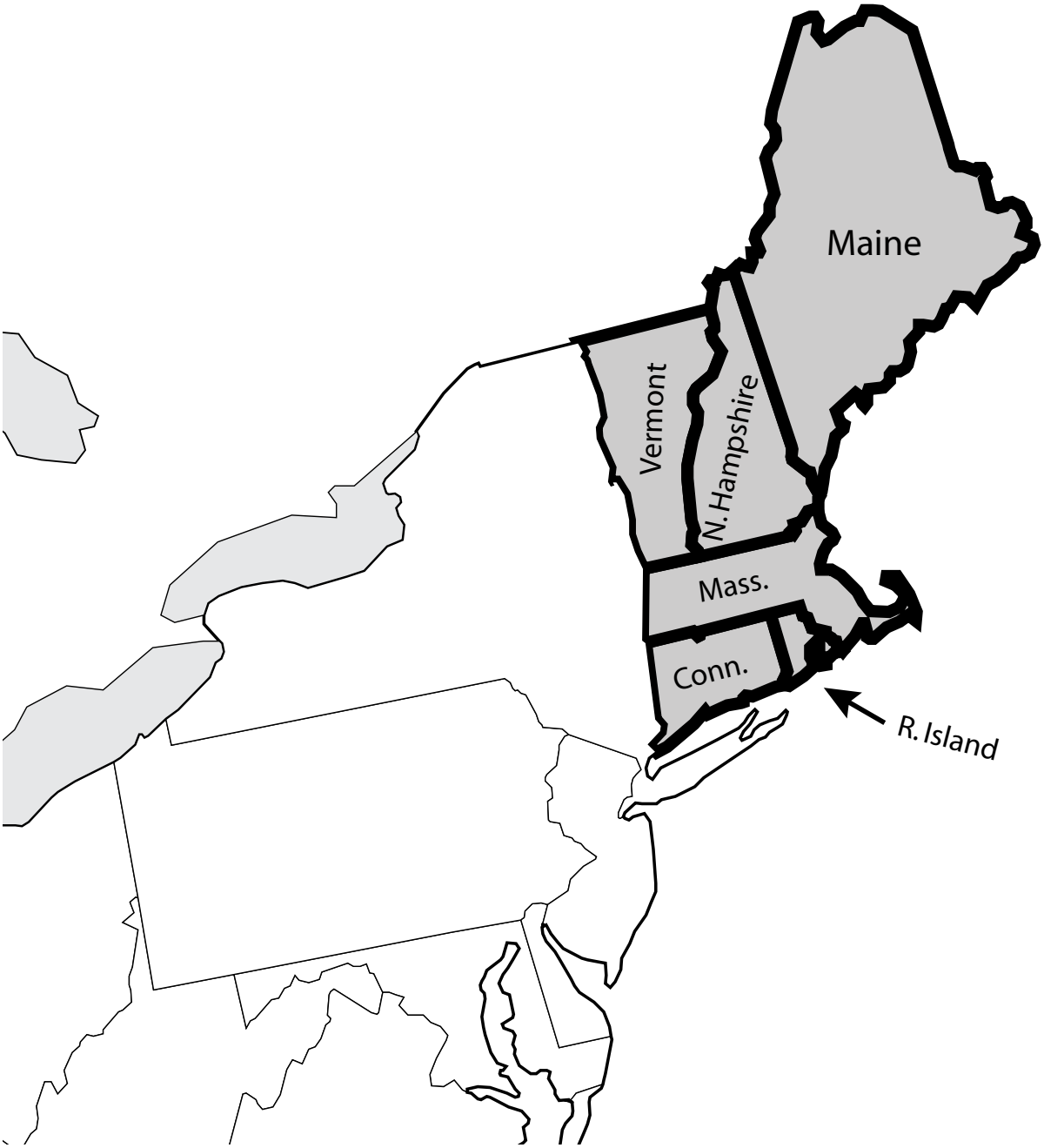

Maine

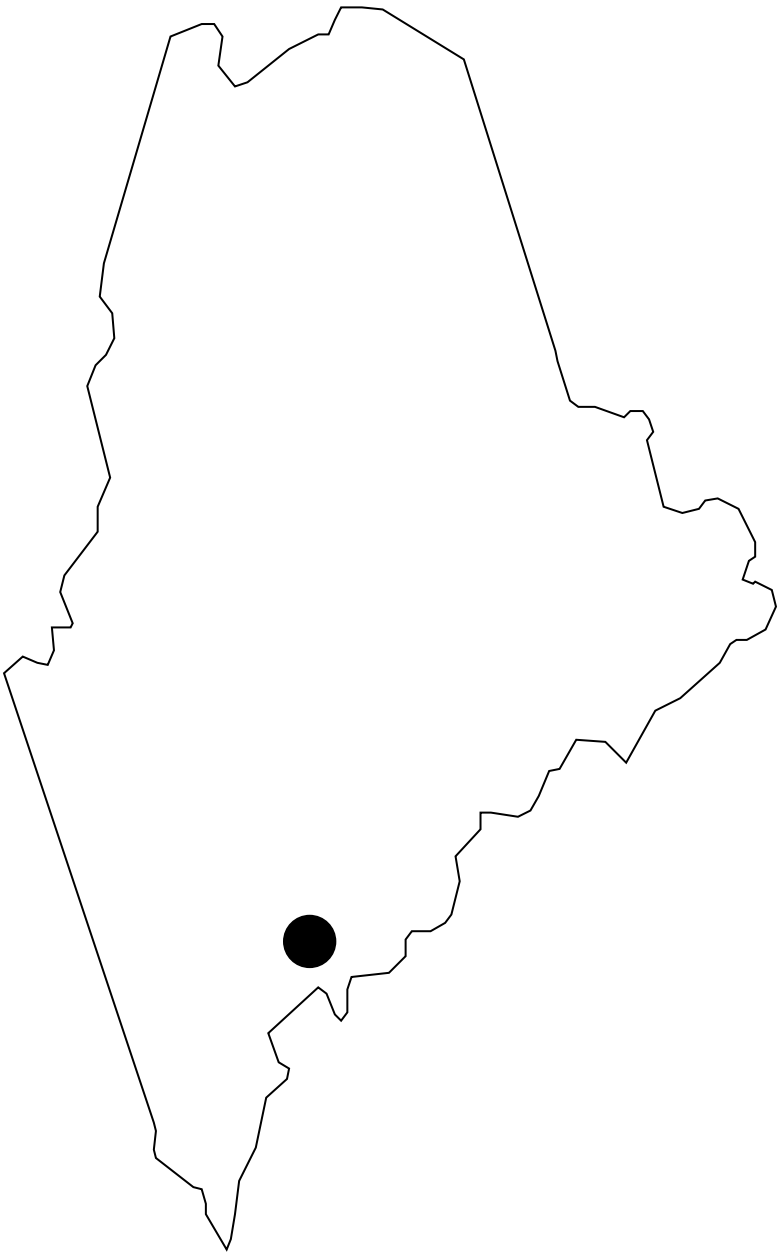

Abbreviation (postal) _____ Capital _____

Nickname _____

Fun Facts _____

_____

_____

Major Rivers, Mountains, Landforms (West)

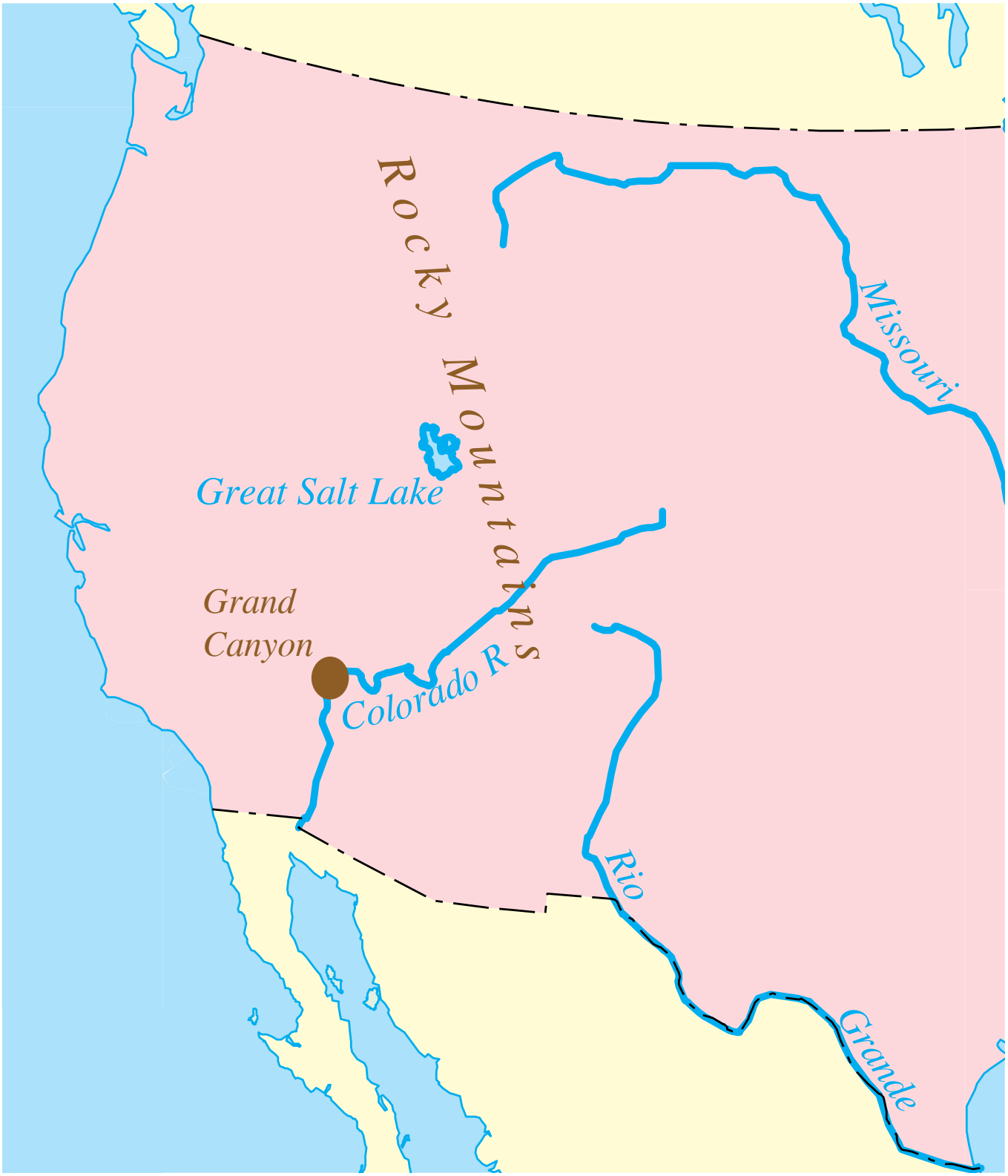

Major Rivers, Mountains, Landforms (East)

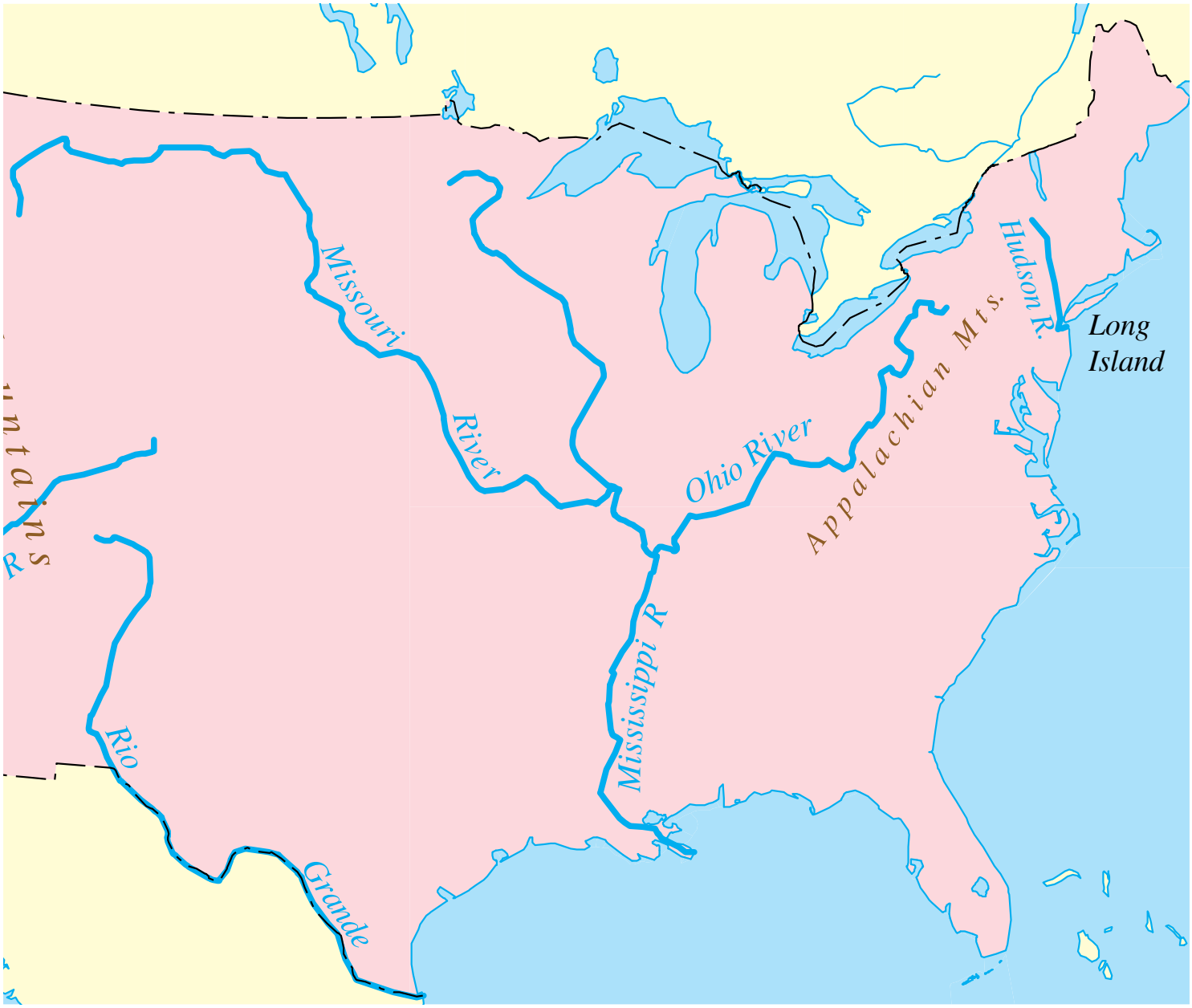

Test on Landforms, Mountains, and Bodies of Water

Name: _____

Date: _____

Grade: _____

1. Which river runs through the Grand Canyon? _____

2. What is the name of the largest mountain range in the eastern United States?

   _____

3. What is a tributary? _____

4. Name two rivers that are tributaries of the Mississippi. _____

   _____

5. Which country lies north of the Rio Grande? _____

6. Which country lies south of the Rio Grande? _____

7. Why is it incorrect to say "Rio Grande River"? _____

   _____

8. What is the biggest river in North America? _____

9. What is the name of the famous historical river in New York state? _____

   _____

10. Who is the explorer for whom this river is named? _____